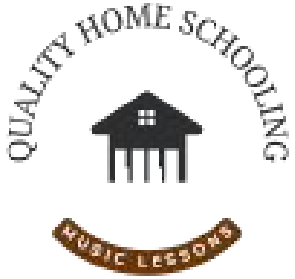

QUALITY IS IN THE HEART

CHEZA MUSIC SCHOOL

OF WHAT WE DO

LESSON 5

Music Theory G2

Quiz: www.chezamusicschool.co.ke/mtg2l5

My Music

CONTENTS

Pitch 01

02 Rhythm 1

Rhythm 2 03

04 Rhythm 3

My Music

CONTENTS

Keys & Scales 1 05

06 Keys & Scales 2

Intervals 07

08 Tonic Triads

CONTENTS

Terms and Signs 09

Terms & Signs for the day:

We have covered all the terms and signs for grade 2. Can you remember them? Test yourself at https://gb.abrsm.org/en/our-exams/online-theory/music-theory-quiz/

In that page, scroll down, click on grade 2 and try out the quiz.

06

Grade 2

Keys and Scales 2

INTERVALS
TONIC TRIADS

My Music

Reminder:

An interval measures the difference in pitch between two notes.

To measure an interval, we count up in degrees from the lower to the higher note.

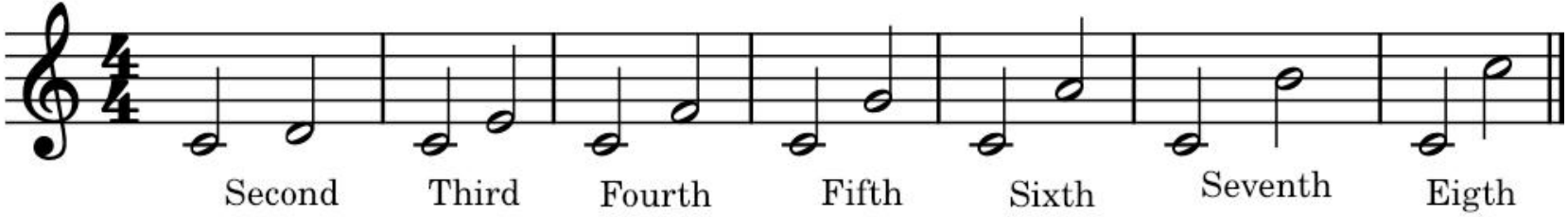

Below are intervals above the tonic in C major:

Relative majors and minors

In grade 2, the lower note of every interval will always be the key note.

It doesn’t matter if the higher note is sharpened, the interval remains the same.

Intervals may appear with the higher note first, but we still count up from the lower note.

Intervals

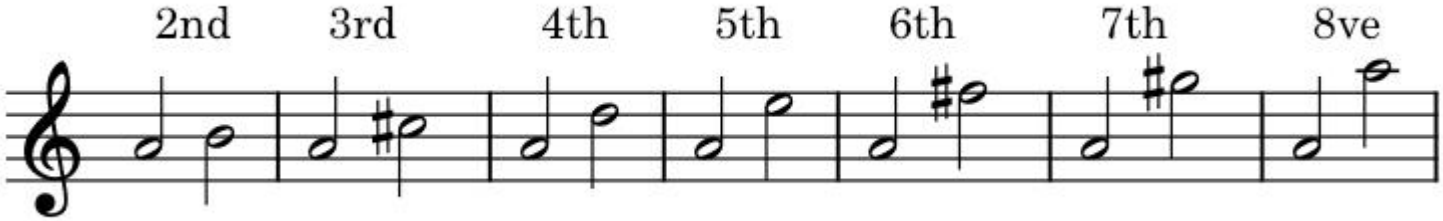

Which key has the intervals shown above?

A major written without key signature.

Which degrees of A major are sharpened?

A major intervals with key signature

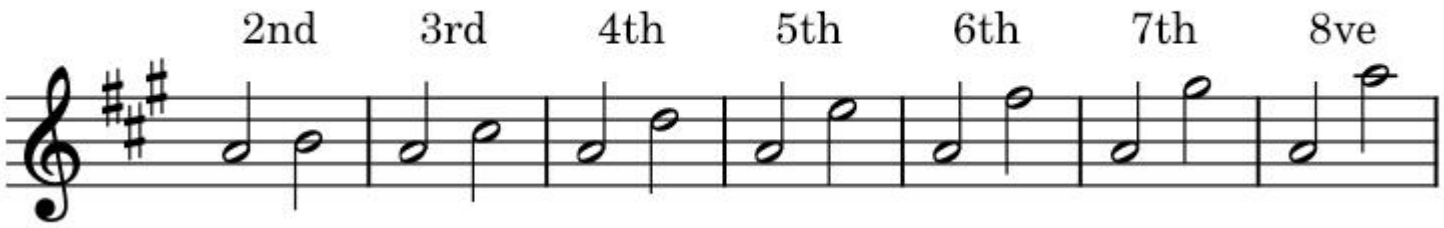

With key signatures, we don’t need accidentals when writing intervals

Can you still see which degrees are sharpened?

Intervals

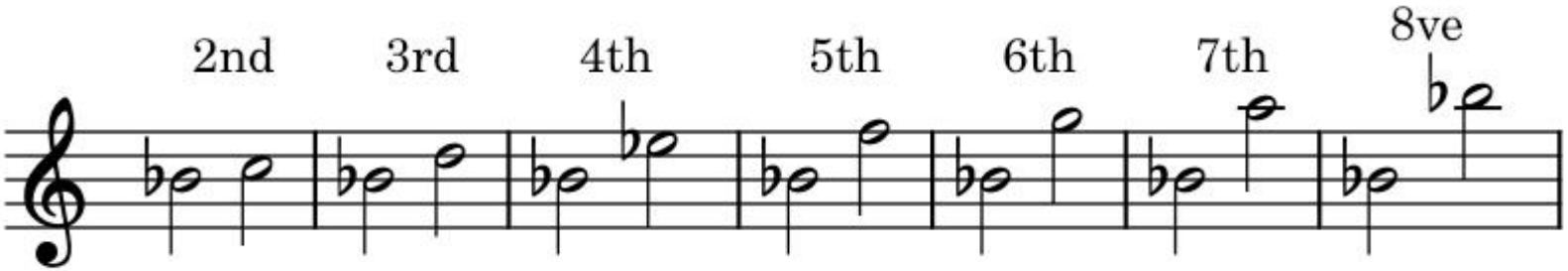

Which key has the intervals shown above?

B flat major written without key signature.

Which degrees of B flat major are flattened?

B flat major intervals with key signature

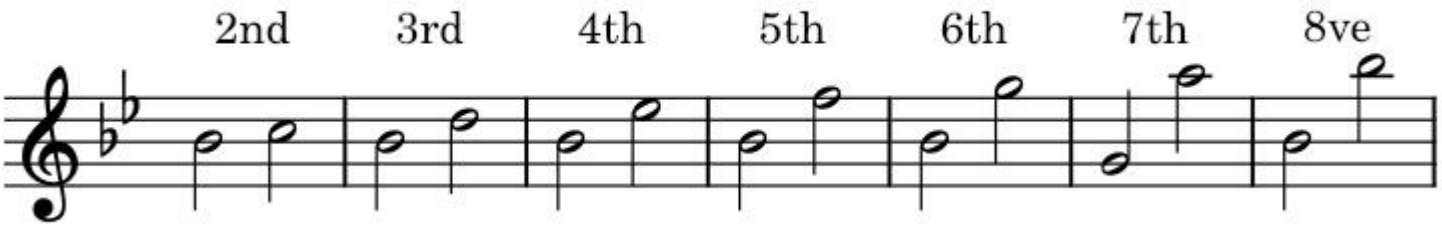

With key signatures, we don’t need accidentals when writing intervals

Can you still see which degrees are flattened?

Intervals

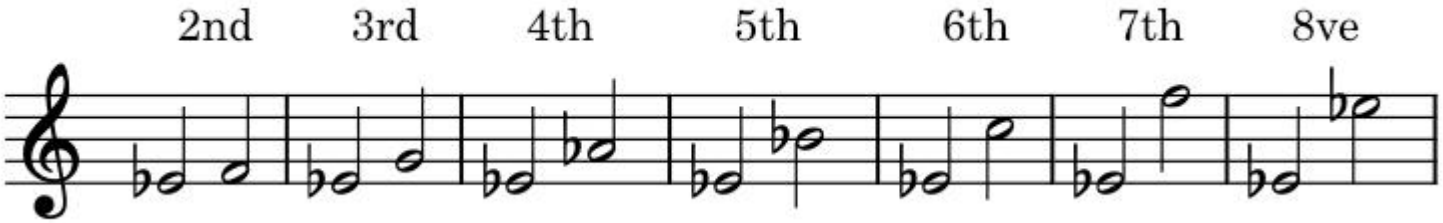

Which key has the intervals shown above?

E flat major written without key signature.

Which degrees of E flat major are flattened?

E flat major intervals with key signature

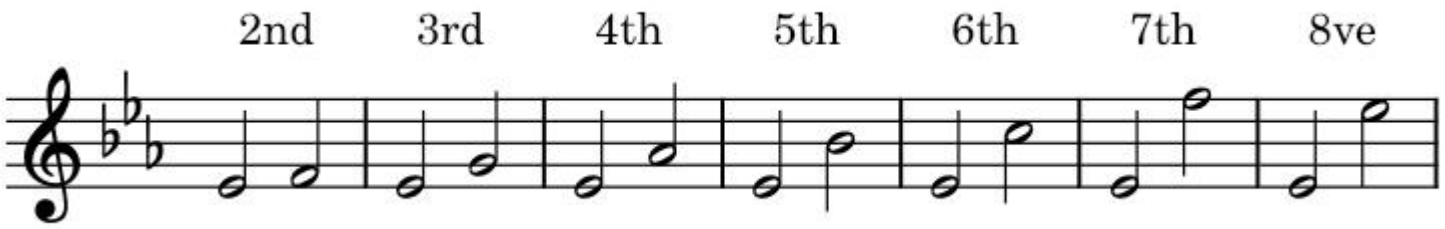

With key signatures, we don’t need accidentals when writing intervals

Can you still see which degrees are flattened?

Intervals

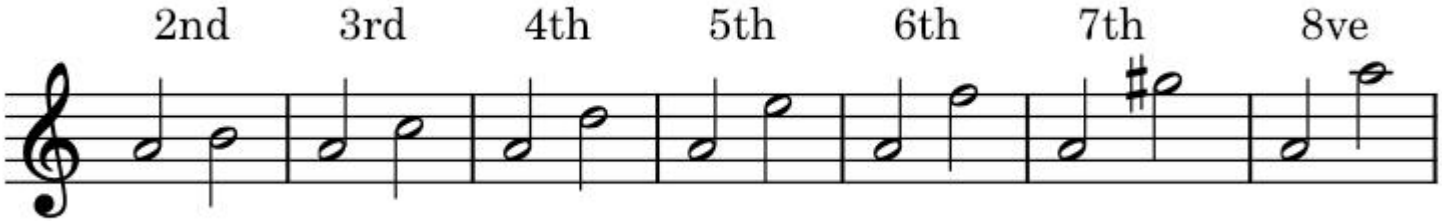

Which key has the intervals shown above?

A minor.

Which degrees of A minor are raised?

Intervals

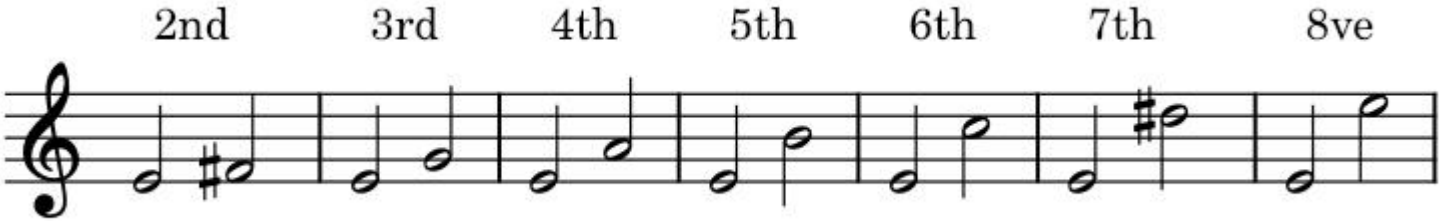

Which key has the intervals shown above?

E minor written without key signature.

Which degrees of E minor are raised?

E minor intervals with key signature

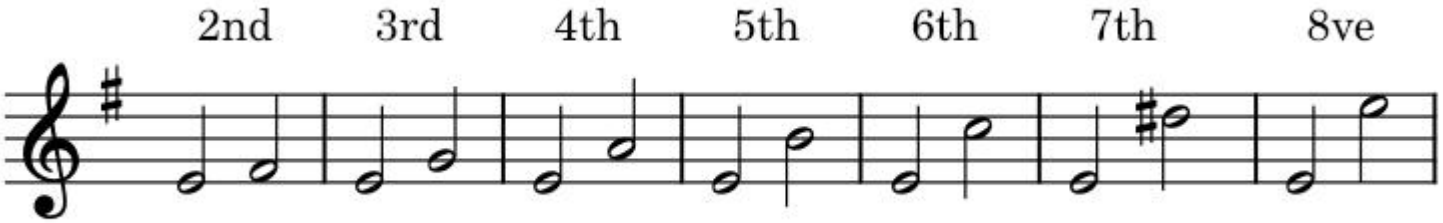

With key signatures, we don’t need accidentals when writing intervals

The raised 7th degree in a minor key, however, should always be there.

Can you still see which degrees are raised by the key signature?

Intervals

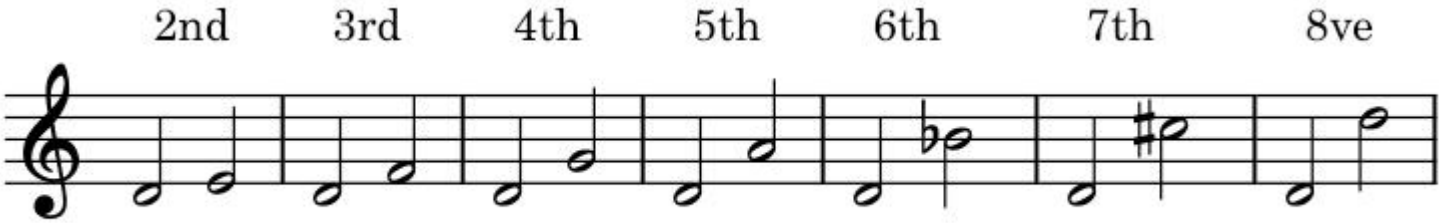

Which key has the intervals shown above?

D minor written without key signature.

Which degrees of E minor are raised?

E minor intervals with key signature

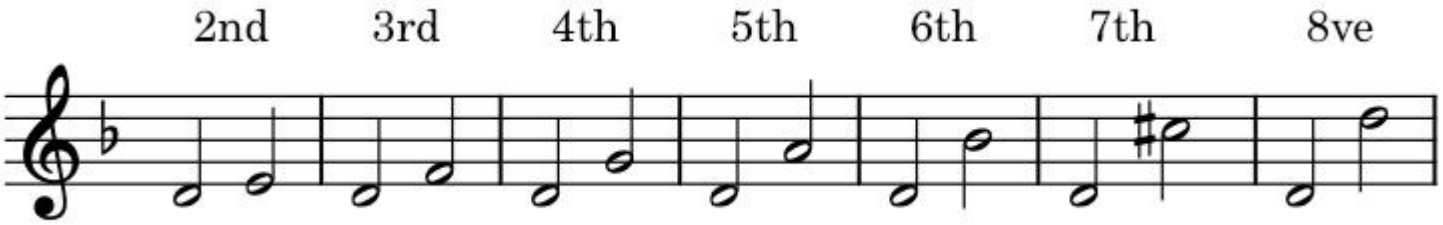

With key signatures, we don’t need accidentals when writing intervals

The raised 7th degree in a minor key, however, should always be there.

Can you still see which degrees are lowered by the key signature?

My Music

Identify these intervals above the tonic

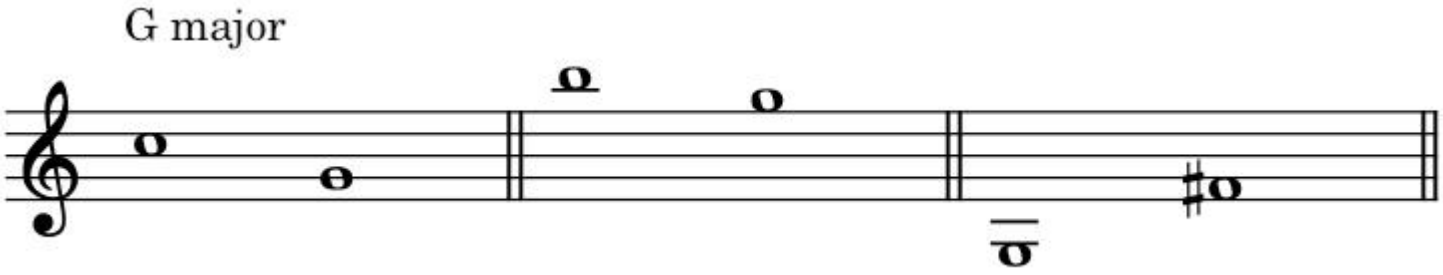

4th 3rd 7th

My Music

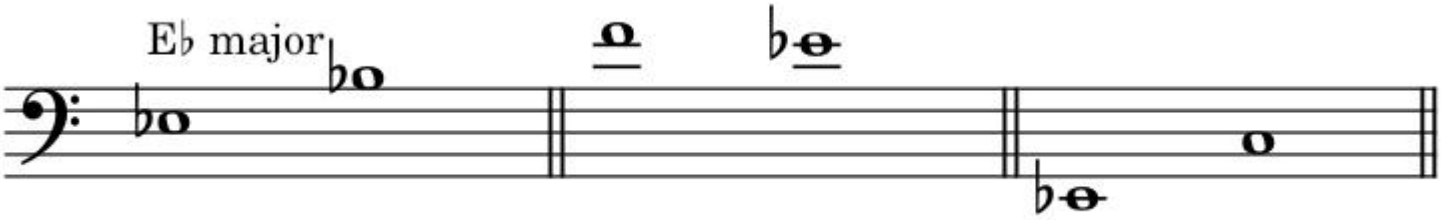

Identify these intervals above the tonic

5th 2nd 6th

My Music

Identify these intervals above the tonic

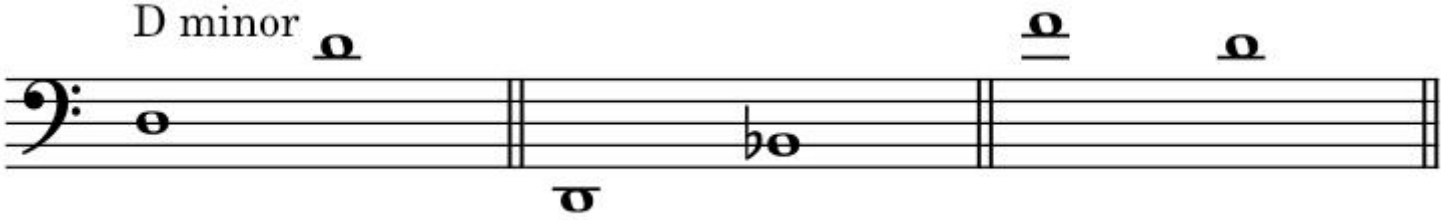

8ve 6th 3rd

My Music

Identify these intervals above the tonic

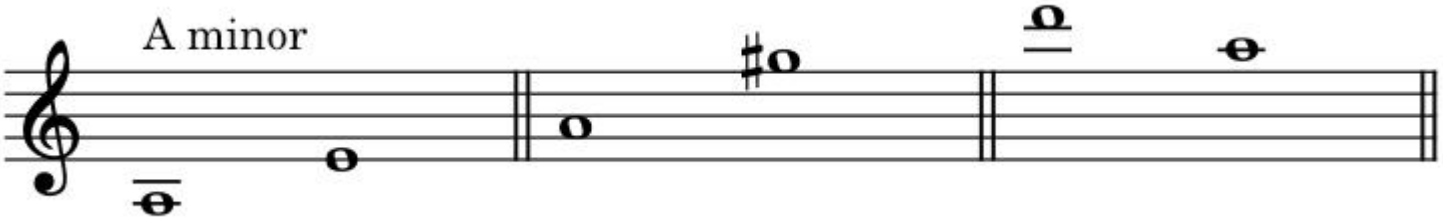

5th 7th 4th

My Music

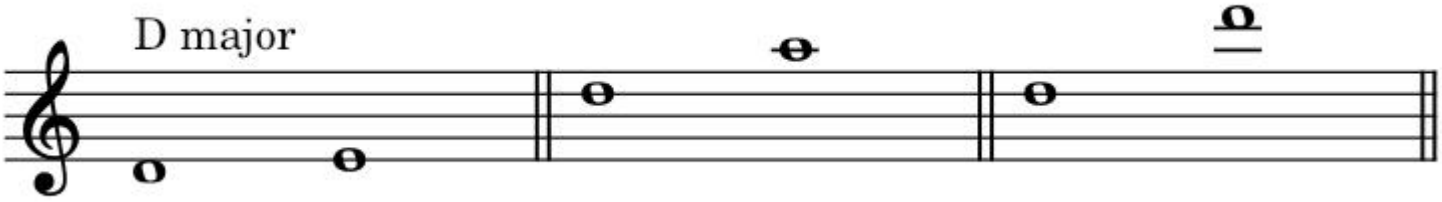

Identify these intervals above the tonic

2nd 5th 8ve

My Music

Identify these intervals above the tonic

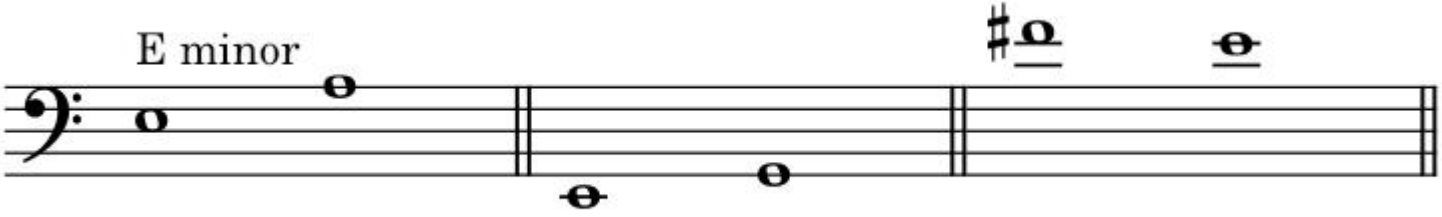

4th 3rd 2nd

My Music

Identify intervals shown by brackets

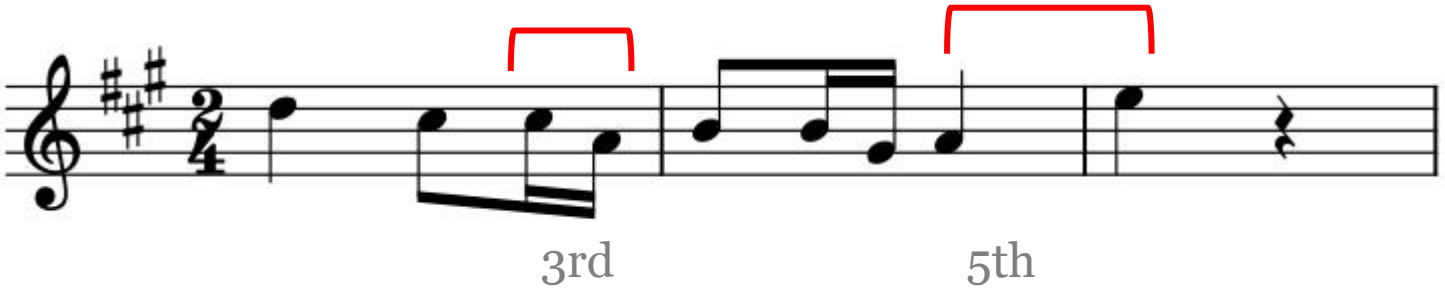

The lower note of every interval is the tonic

My Music

Identify intervals shown by brackets

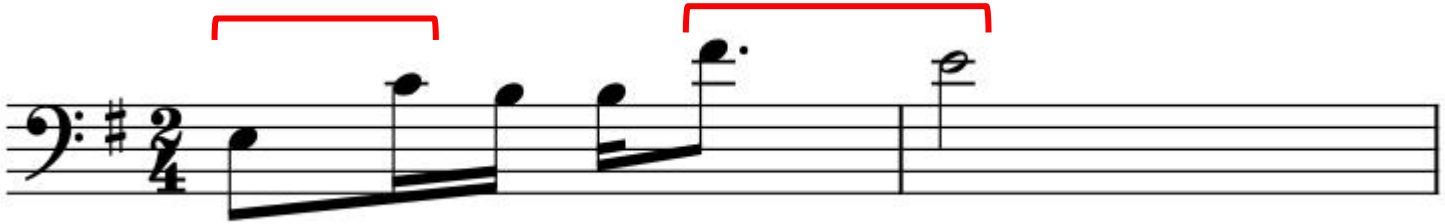

The lower note of every interval is the tonic

6th

2nd

My Music

Name the key of each tonic triad below

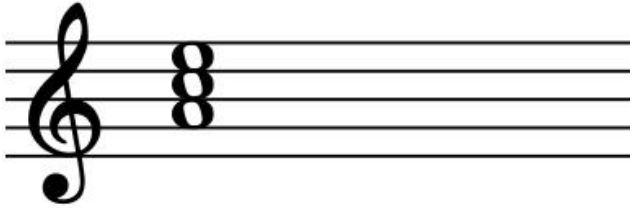

A minor

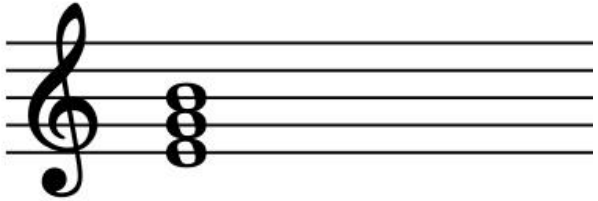

E minor

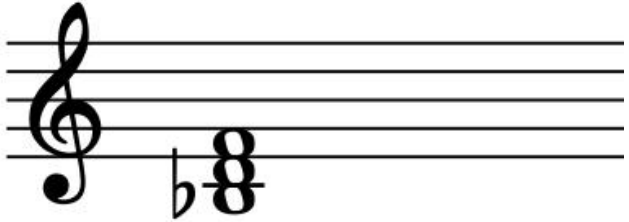

B flat major

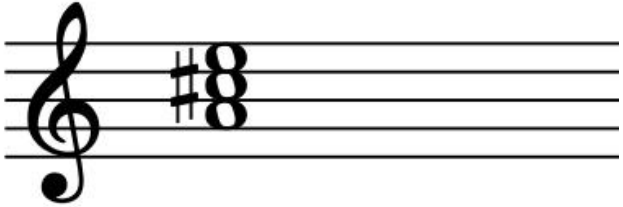

A major

My Music

Name the key of each tonic triad below

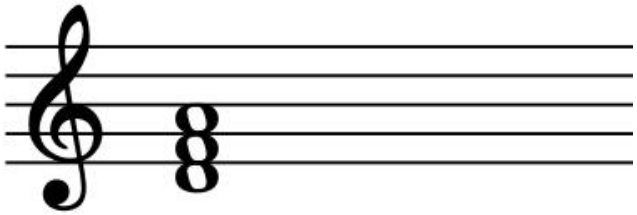

D minor

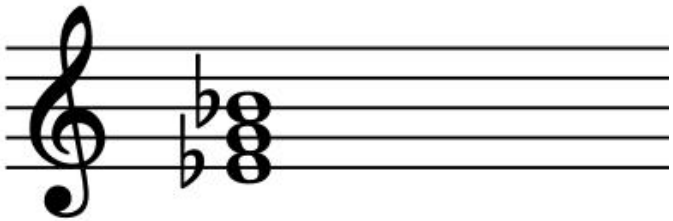

E flat major

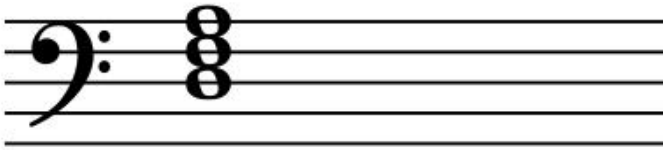

D minor

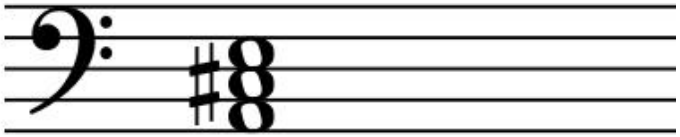

A major

My Music

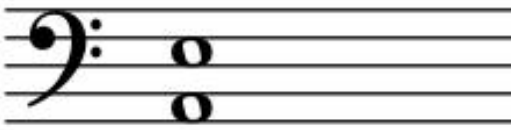

Which note is missing to make this a tonic triad of A major?

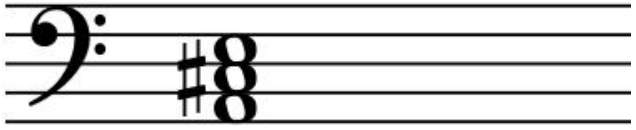

My Music

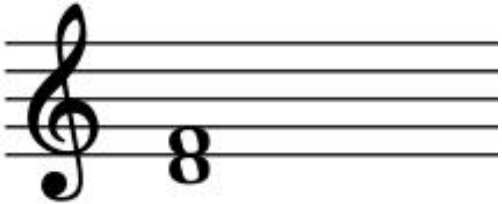

Which note is missing to make this a tonic triad of B flat major?

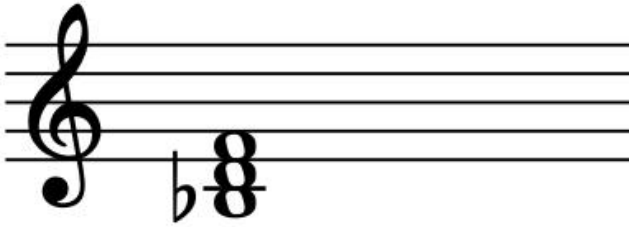

QUALITY HOME SCHOOLING

MUSIC LESSONS

QUALITY IS IN THE HEART

CHEZA MUSIC SCHOOL

OF WHAT WE DO

Thank you, Friends

Quiz: www.chezamusicschool.co.ke/mtg2l5